Music Theory Maestro *Advanced Intervals Worksheet*

Exercise 1: Identify these intervals:

a)	b)	c)	d)
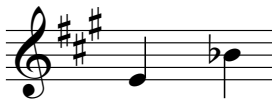	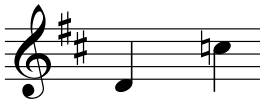	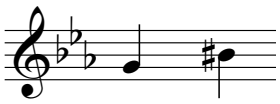	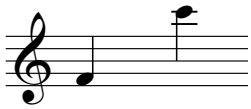
e)	**f)**	**g)**	**h)**
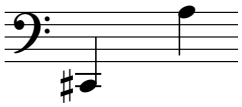	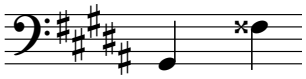	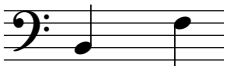	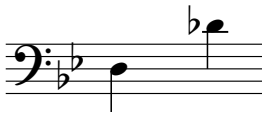

Exercise 2: Draw the upper note to create the named interval:

a)	b)	c)	d)
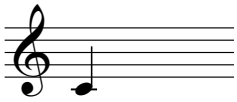	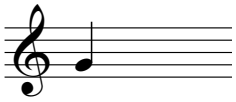	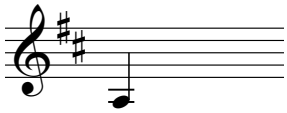	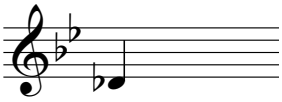
Compound Minor 3rd	Augmented 5th	Major 13th	Diminished 7th
e)	**f)**	**g)**	**h)**
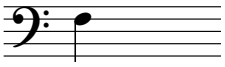	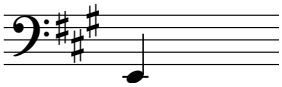	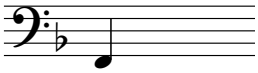	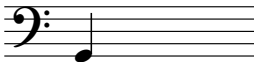
Augmented 4th	Minor 9th	Compound Perfect 4th	Augmented 7th

© Copyright Music Theory Maestro 2025